Y4 – Maths – Shape – Lesson 2 – Answers

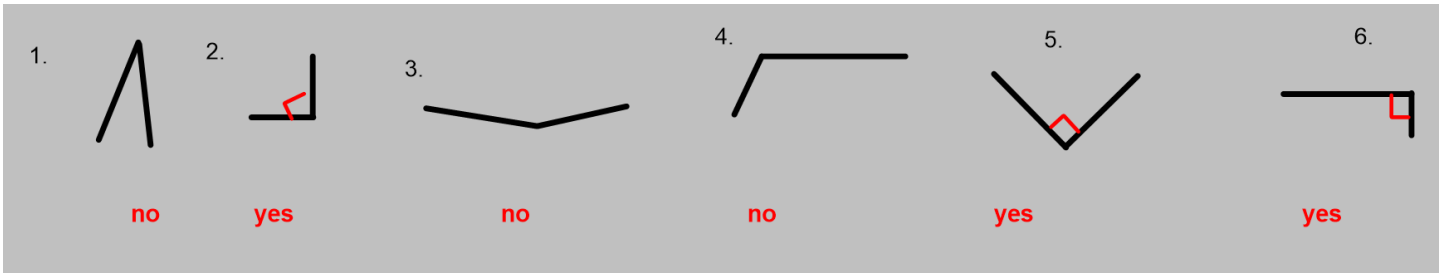

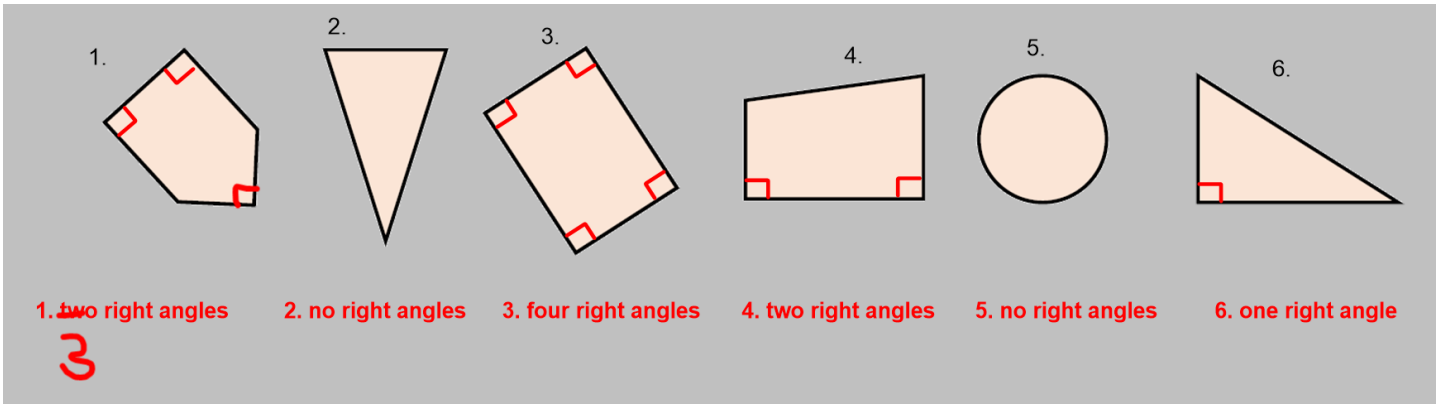

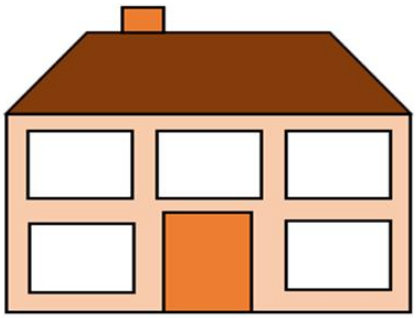

How many right angles can you see in this image?

Can you create your own image with the same number of right angles?

There are 34 right angles.