1) Complete the table.

Calculation	Model/Image			Column Method
	H	T	O	
	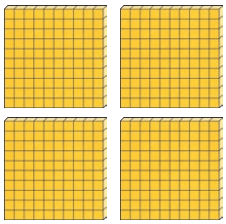	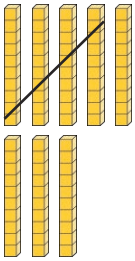	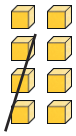	
567 + 31 = 598	H	T	O	
	H	T	O	

		8	2	4			
	+		4	3			

2) Use column addition and subtraction to solve these bar models.

251	28

697	
	630

888	
35	